Plot for values of x from -3 to 3.

$y = 2x^2 + 3$

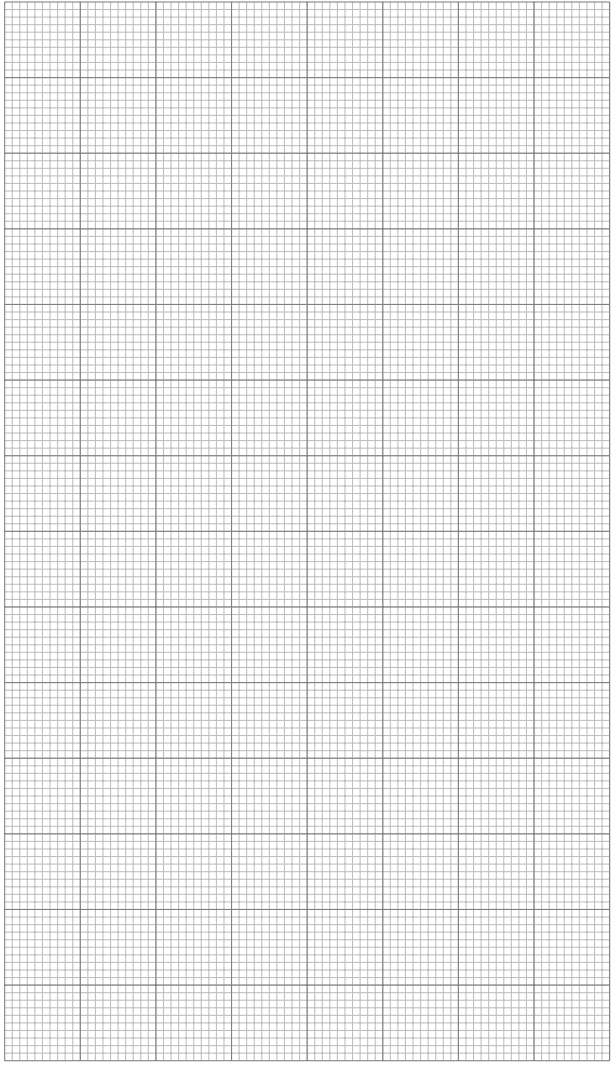

$y = 4x^2 - 5$

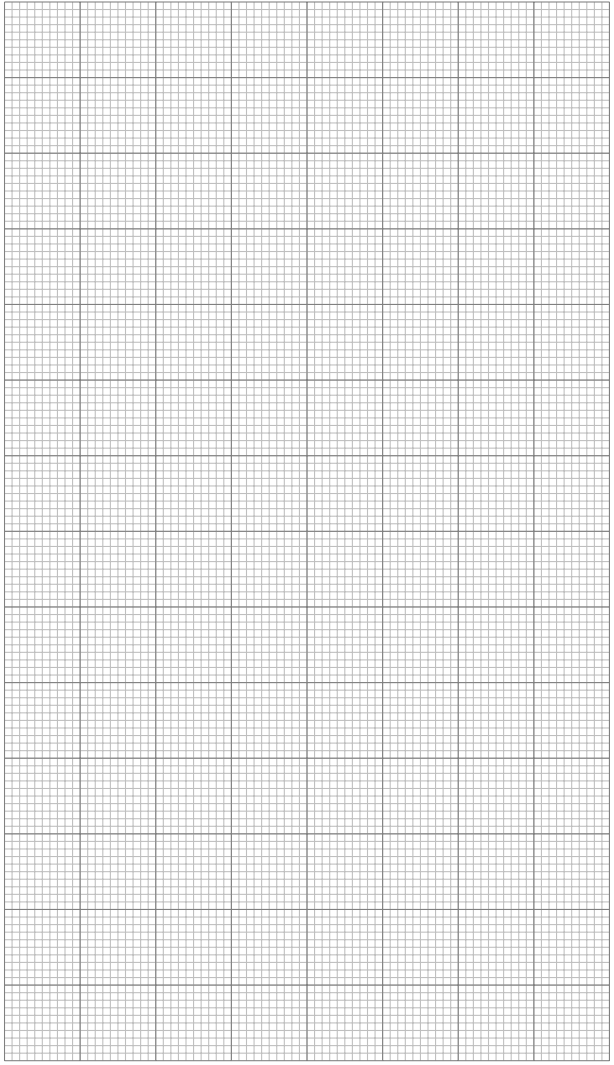

Plot for values of x from -3 to 3.

$y = 6x^2 + 7$

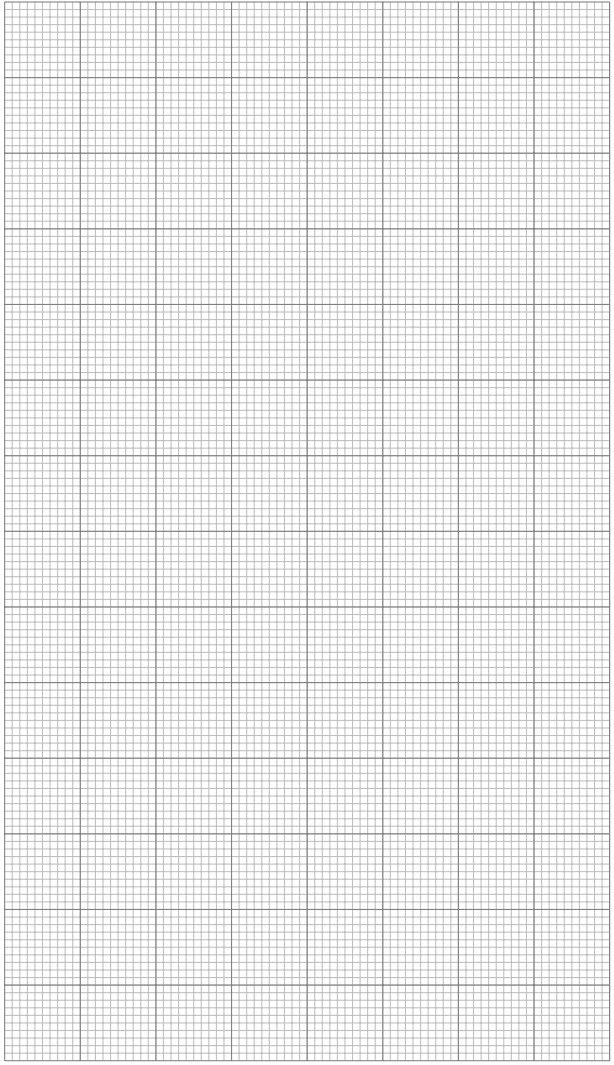

$y = -5x^2 - 1$

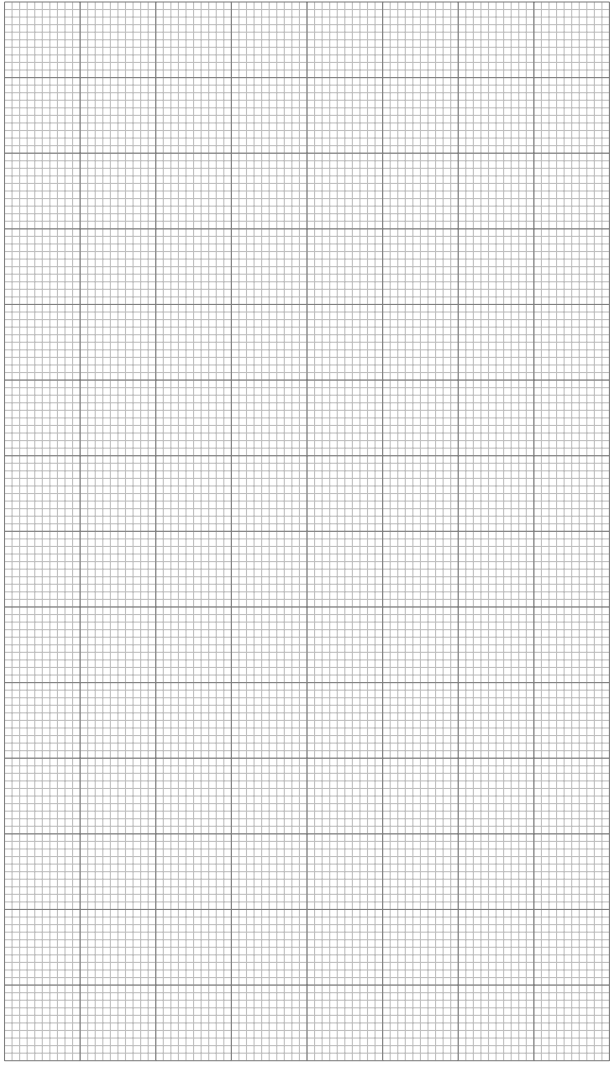

Plot for values of x from -3 to 3.

$y = -2x^2 - 5x + 1$

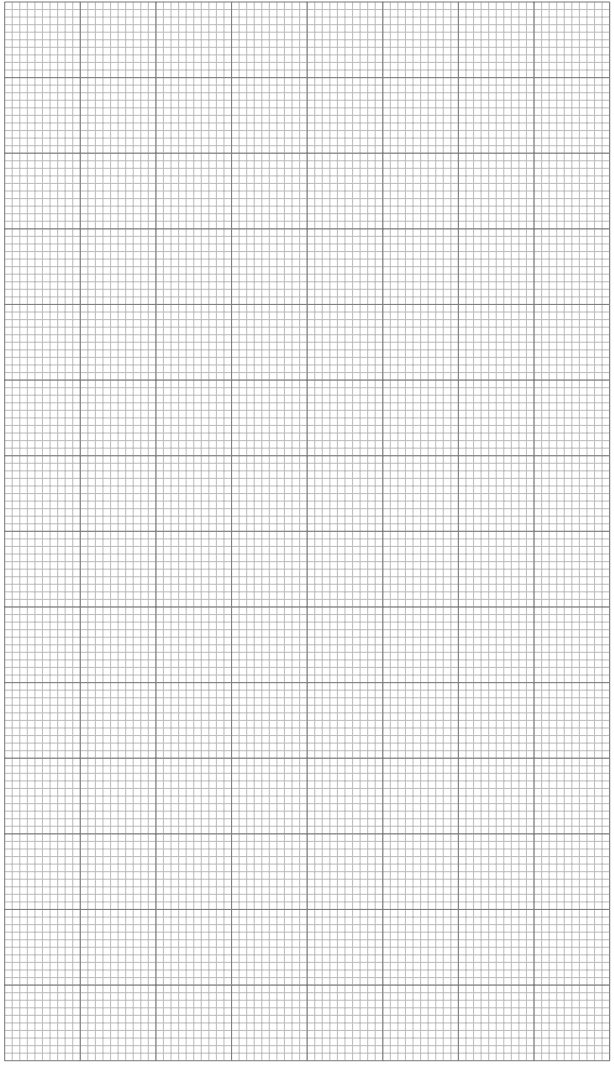

$y = -2x^2 + 3x - 1$

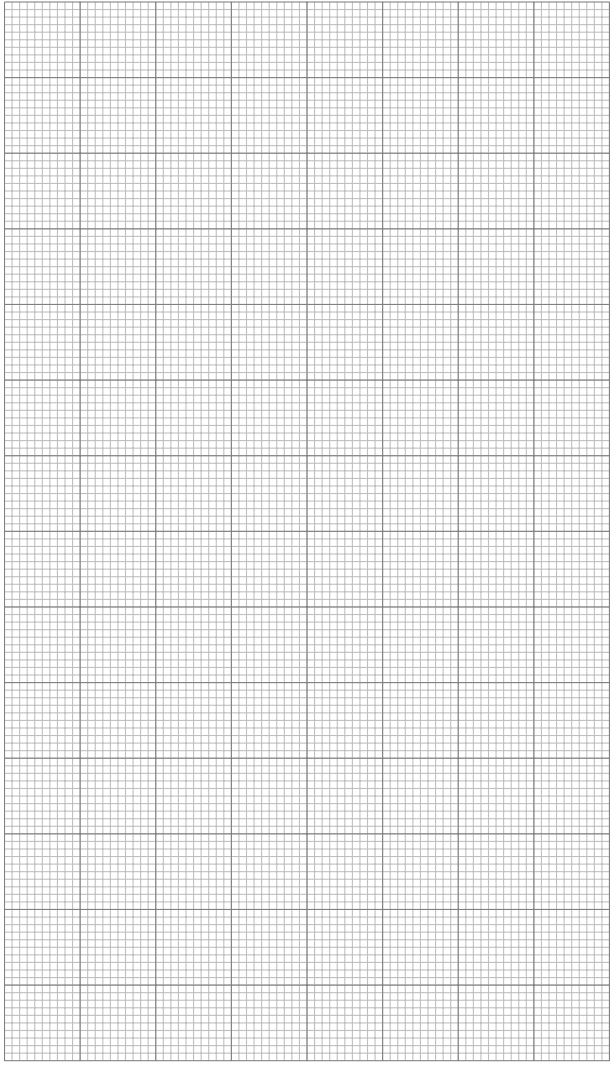

Plot for values of x from -30 to 30.

$y = -10x^2 + 40$

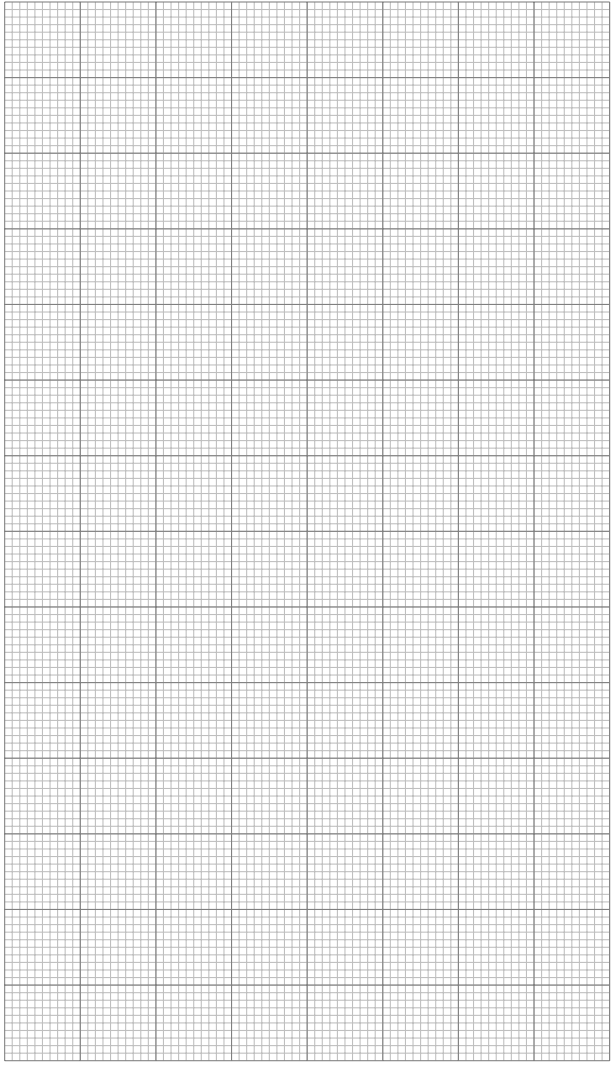

$y = 10x^2 + 100$

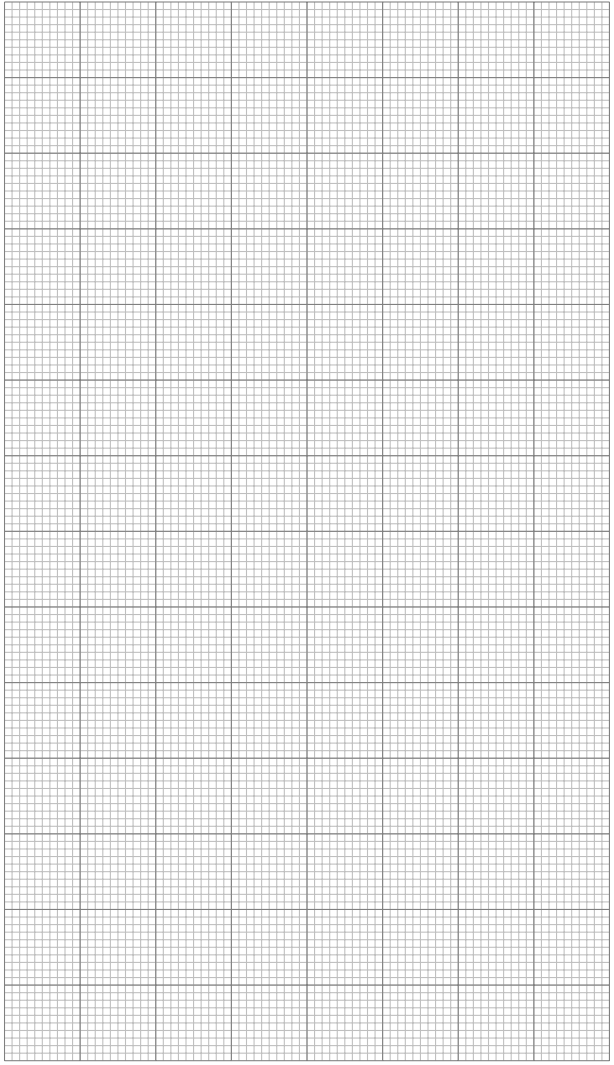

Plot for values of x from -3 to 3.

$y = 6x^2 + 6x + 1$

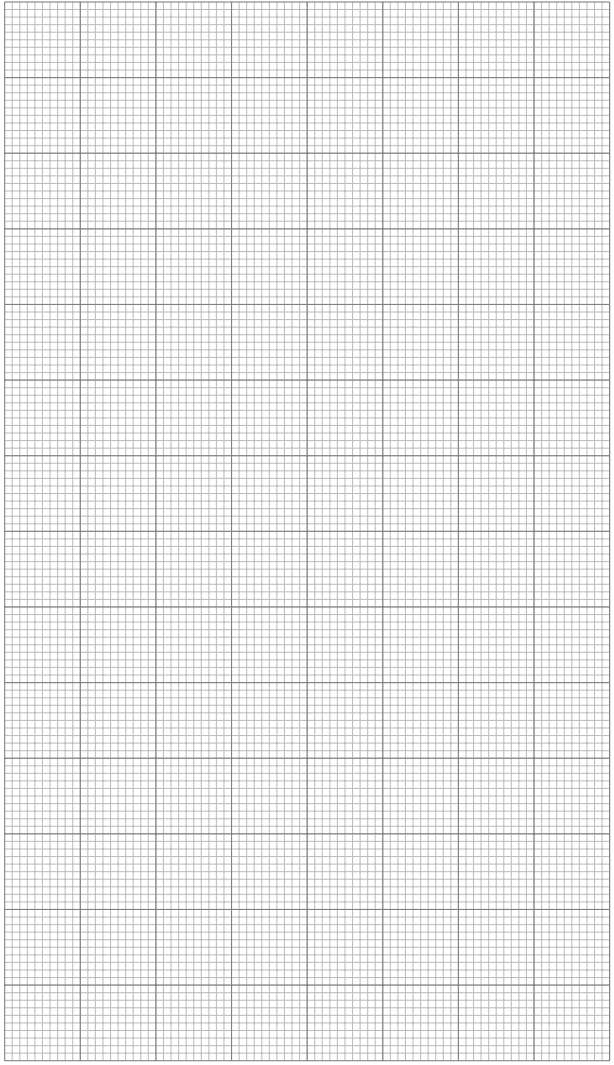

$y = -6x^2 + 6x - 1$

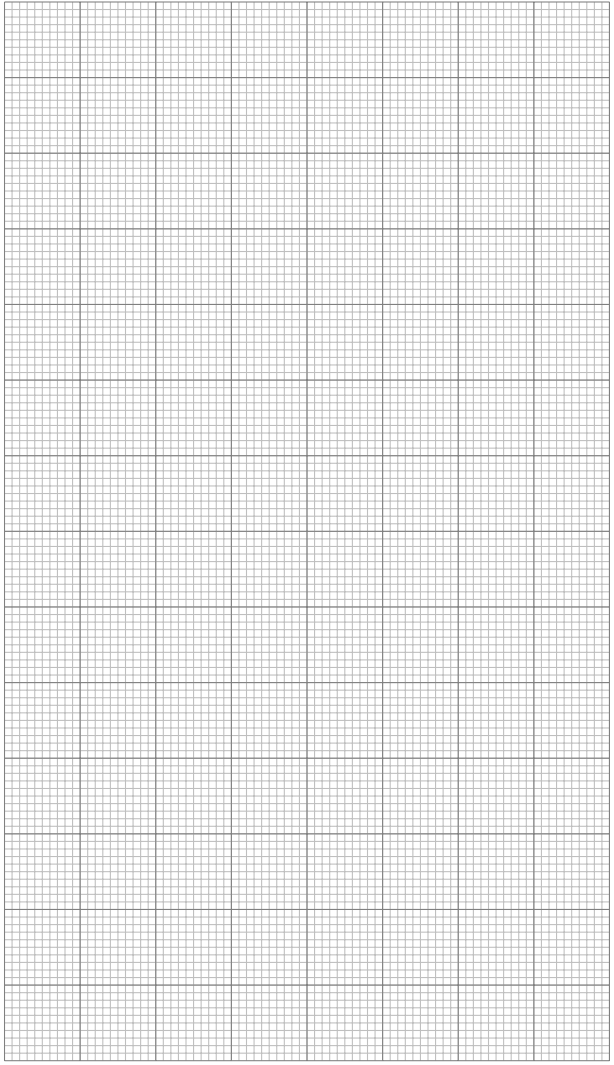

Plot for values of x from -3 to 3.

$y = 12x^2 - 3x - 1$

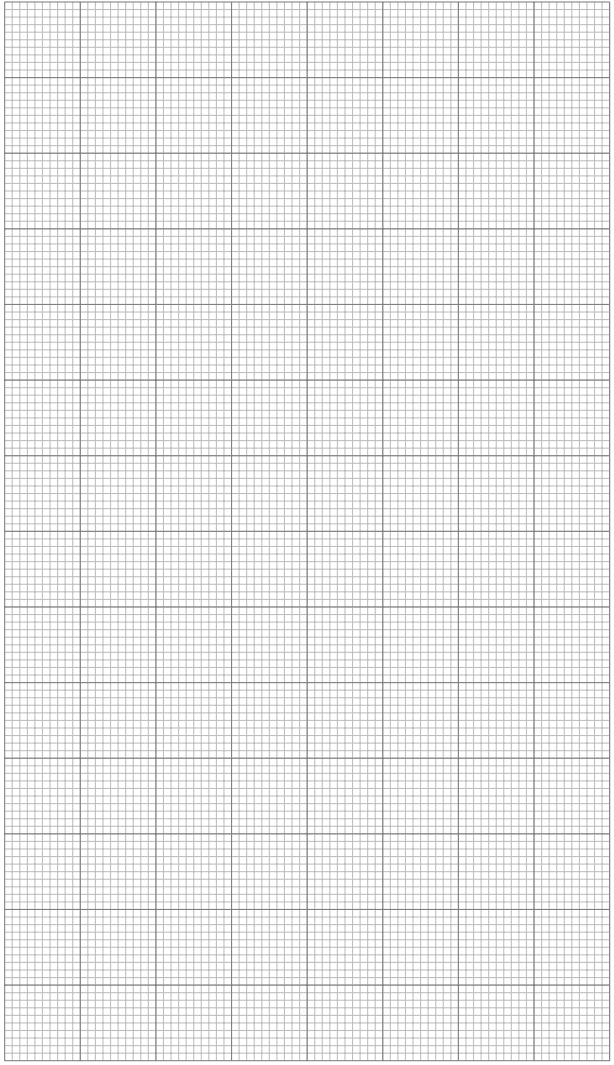

$y = 2x^2 - 12x - 1$

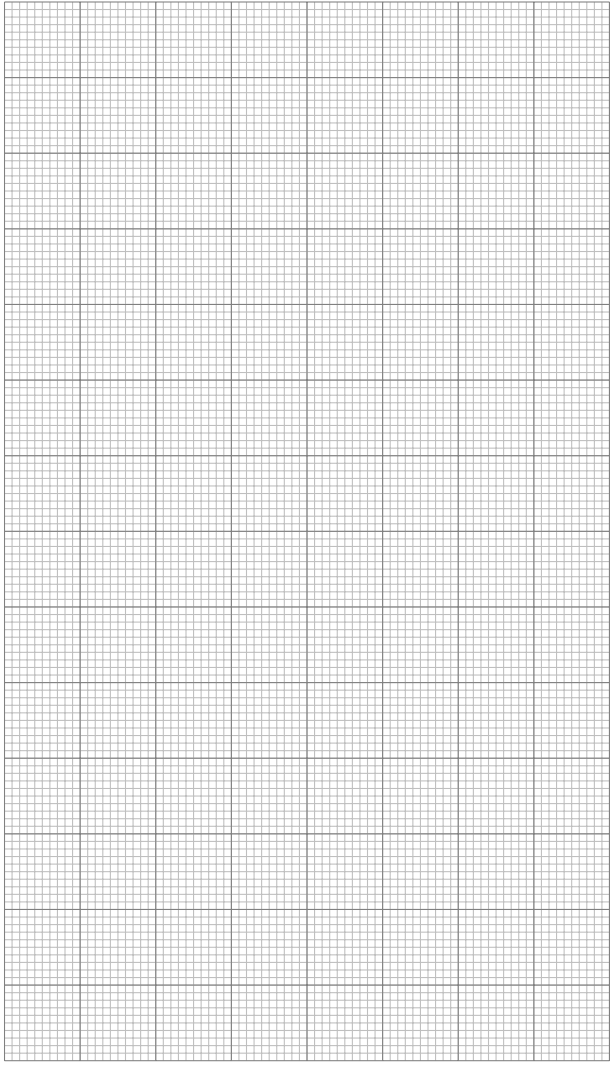